CLIMATE AND SEASONS REVIEW

Energy Transfer

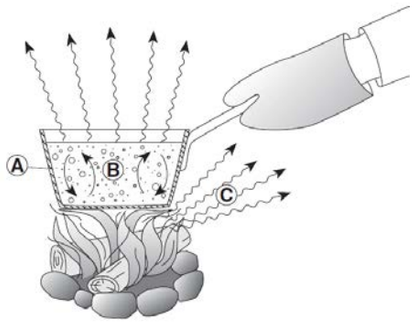

Identify the types of energy transfer represented by A, B, and C in the diagram to the right.

A. _____

B. _____

C. _____

Greenhouse Effect

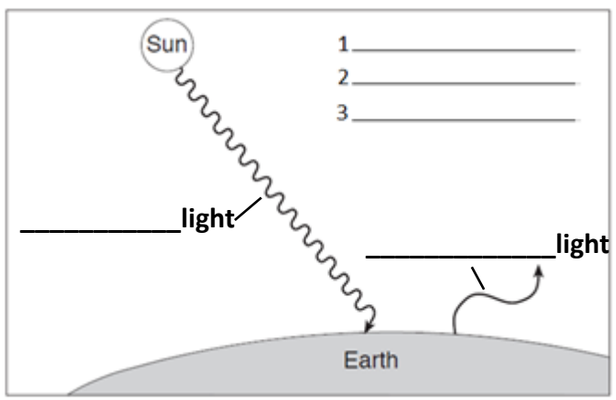

Label the two different wavelengths of light that are involved with the Greenhouse Effect. Then write the 3 main greenhouse gases that trap outgoing radiation on lines 1, 2, and 3.

Sun's Path

1.

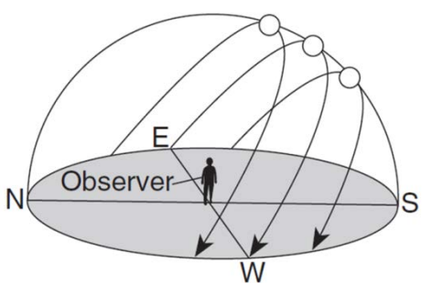

On the diagram to the right, place an "X" at the location of sunrise on June 21st.
2. *Place an "O" at the location of sunset on December 21st.*
3. *Label the position of the Sun "Equinox" where it represents its position at Solar Noon on September 23rd or March 21st.*

Global Climate Belts

1.

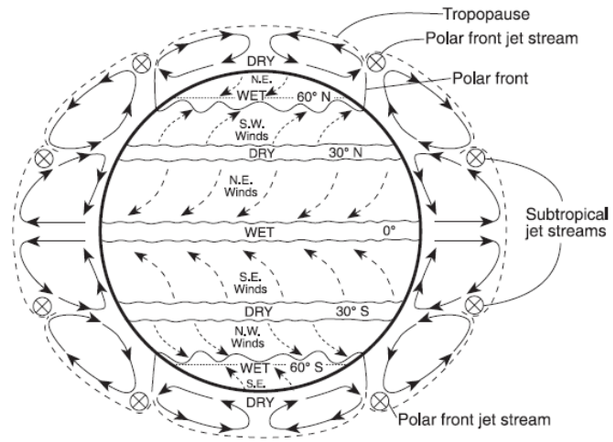

Color all of the DRY climate belts on the map YELLOW.
2. *Color all of the WET climate belts on the map GREEN.*
3. *Circle the wind belt that affects the air over NYS.*

Greenhouse Gases

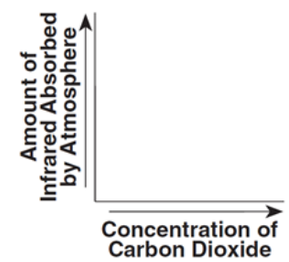

Complete the graph to the right by drawing a line that shows the relationship between the two variables

Climate Patterns

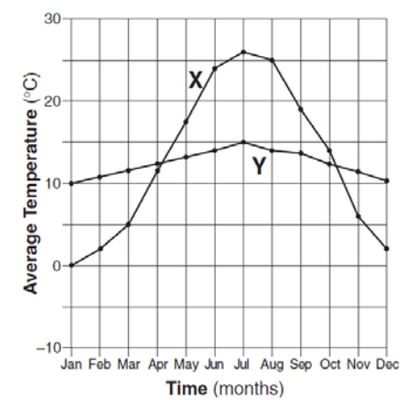

The graph to the right shows the temperature of two different cities located at the same latitude and elevation in North America. What is most likely causing the differences in temperatures for these two cities throughout the year?

_____

_____

_____

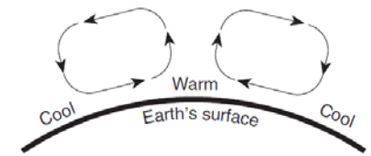

Energy Transfer

The motion of the air in the diagram to the left represents what type of energy transfer?

_____

Climate and Mountains

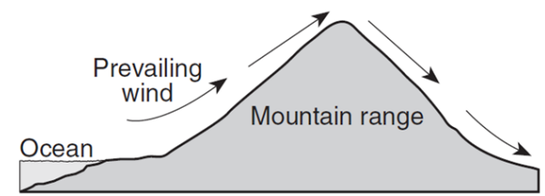

On the diagram below, draw clouds with rain on the side of the mountain where there is most likely precipitation occurring.

Also, label the following:

Windward	*Leeward*	*Warm*
Cool	*Wet*	*Dry*

Land Breeze and Sea Breeze

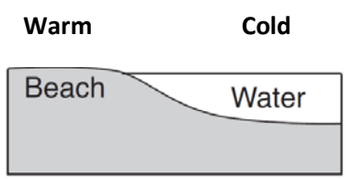

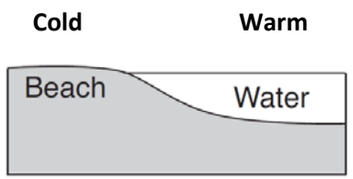

Label the diagrams below with the following:

DAY or NIGHT

LAND BREEZE or SEA BREEZE

Draw the convection currents in the air that would form over the beach and water on the two diagrams.

Sun's Path

1.

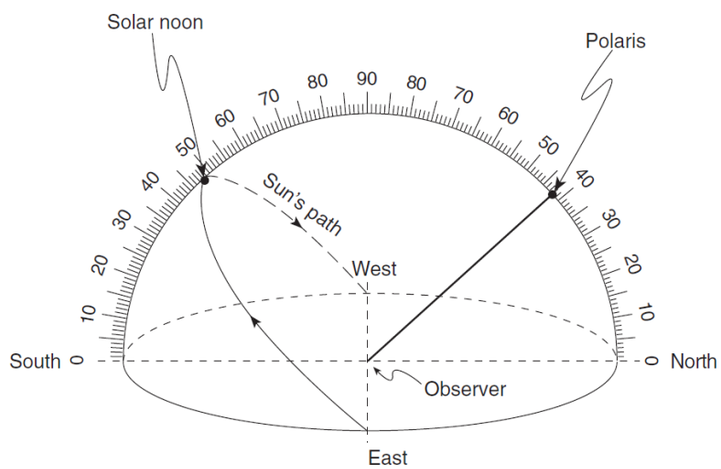

What is the latitude of the observer in the diagram below? _____
2. *What day of the year could be represented by the diagram?* _____
3. *Draw the path the sun would take on June 21st.*

Ocean Currents

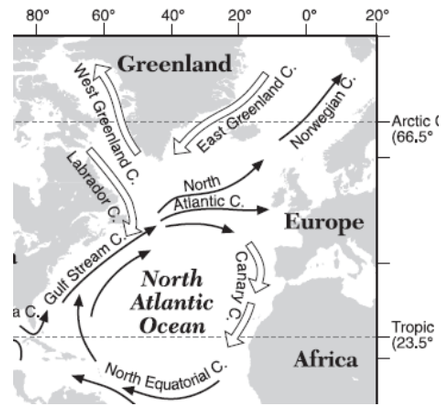

On the diagram below, color all of the warm currents RED and all of the cold currents BLUE.

Day and Night

The map to the right shows where the surface of the Earth is experience day (white) and night (gray).

1. *What day of the year does this map represent?*
2. *How many hours of daylight does the South Pole experience on this day?*
3. *Why does the North Pole receive no insolation on this day?*

Shadows

The diagram to the right shows the shadow created by a wooden rod in the ground at solar noon in NYS. Use the shadow to label points A, B, C and D with the correct compass direction.

Seasons

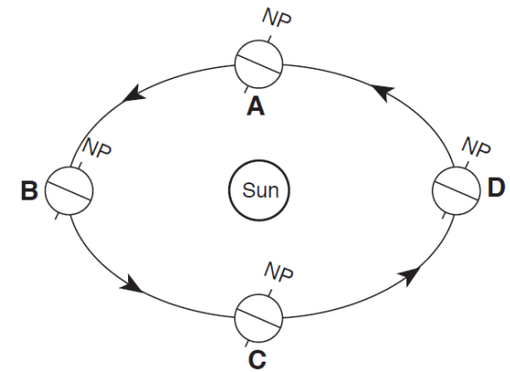

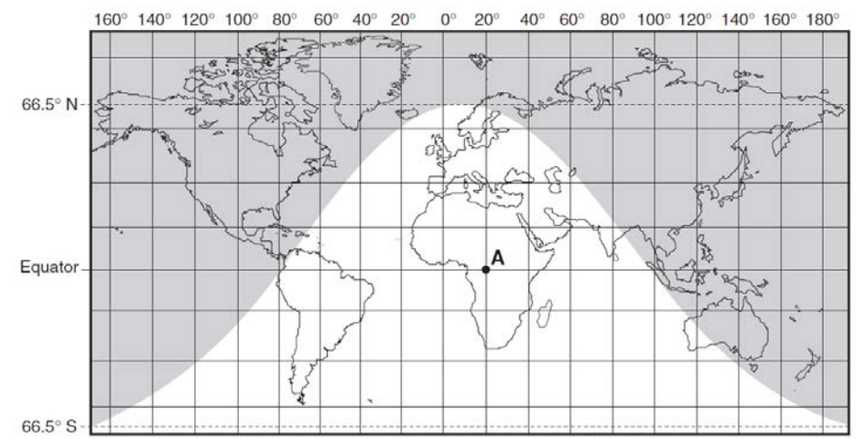

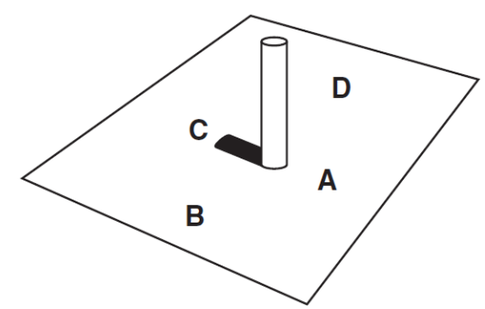

Match the positions of the Earth (A, B, C, D) with the day of the year.

_____ Summer Solstice

_____ Spring Equinox

_____ Fall Equinox

_____ Winter Solstice